Colégio Cellula Mater

O futuro é agora!

São Vicente, ___ de_____ de 2015.
Nome: _____.
Nº: _____ Ano: 1° ano ____ Profª Andressa

AVALIAÇÃO DE MATEMÁTICA

1) Complete com os números de 1 a 10. **(1,0-0,15)**

	2			5			8		

2) Complete para que os números fiquem em ordem crescente. **(2,0-0,17)**

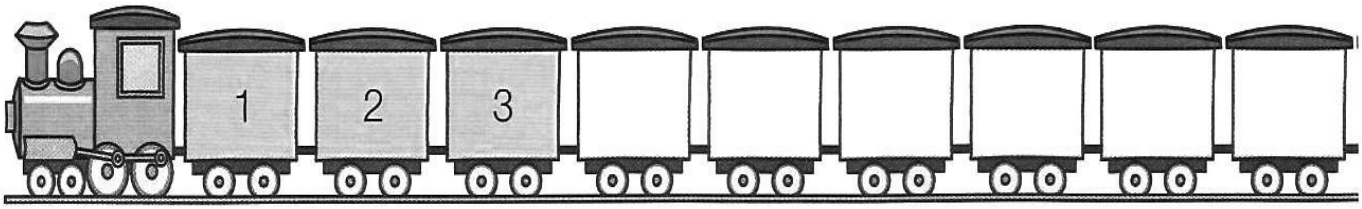

Agora, continue em ordem decrescente.

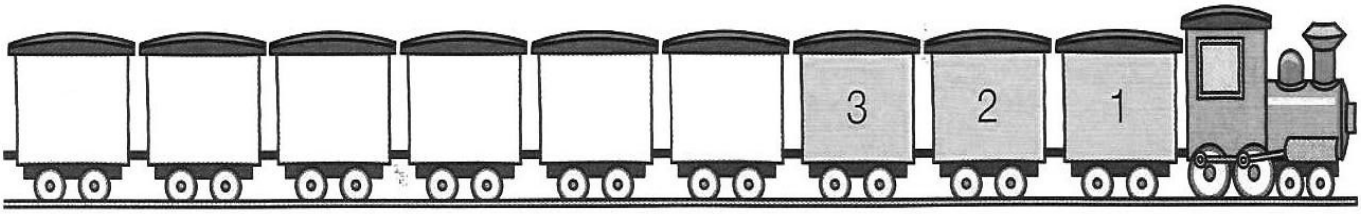

3)

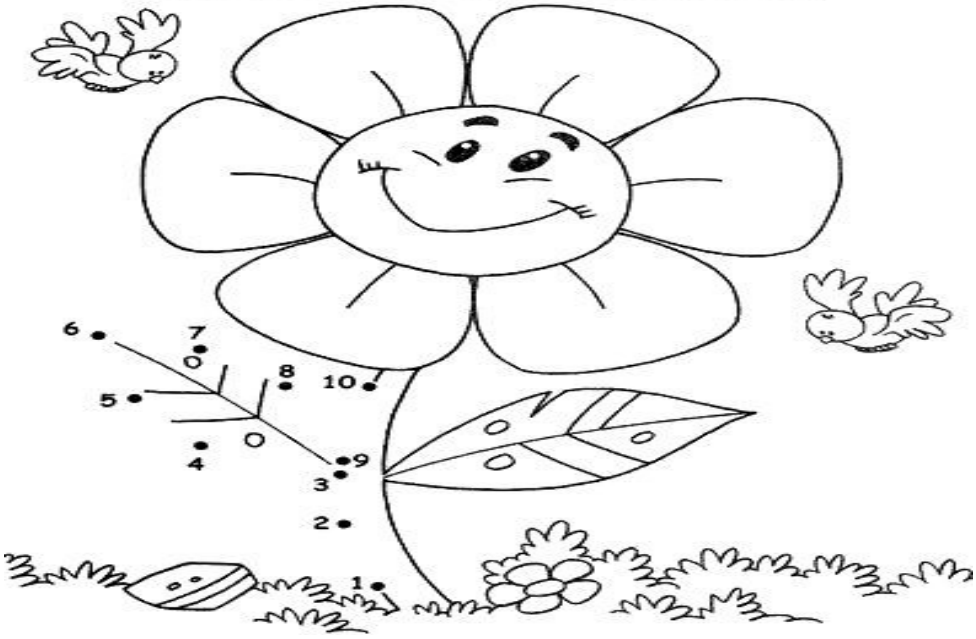

LIGA-PONTOS **(1,0)**

LIGUE OS PONTINHOS DE 1 A 10.

4) Faça um desenho em cada quadrado, utilizando as linhas retas e as linhas curvas. **(1,0-0,5)**

Linhas retas	Linhas curvas

5)

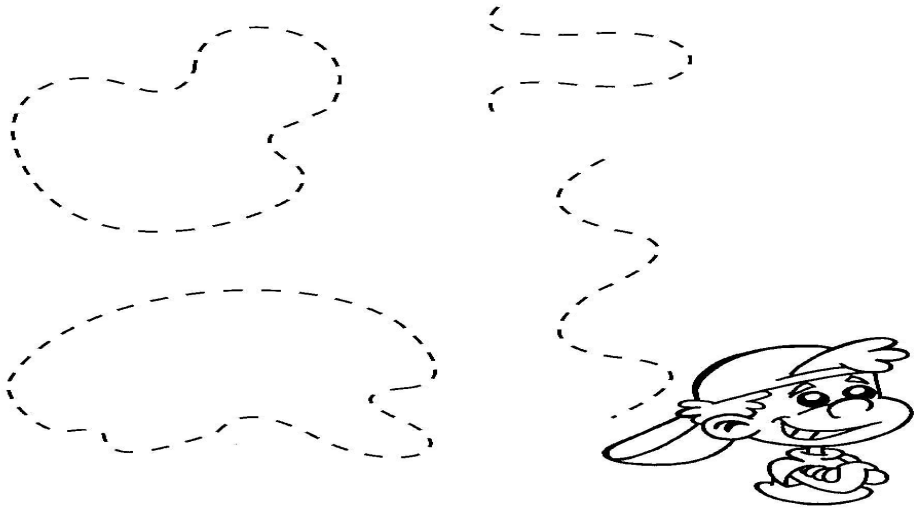

Cubra de lápis vermelho as linhas abertas e de azul as linhas fechadas.**(1,0-0,5)**

6)

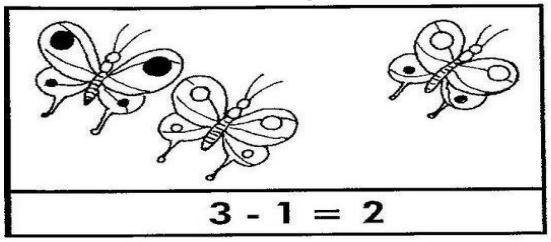

Resolva a subtração. **(2,0-0,4)**

3 - 1 = 2

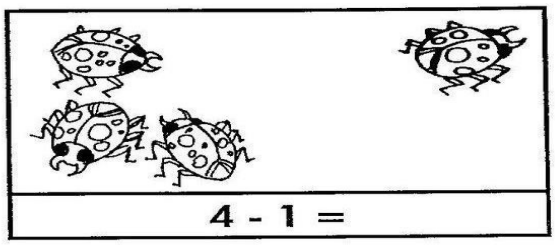

4 - 1 =

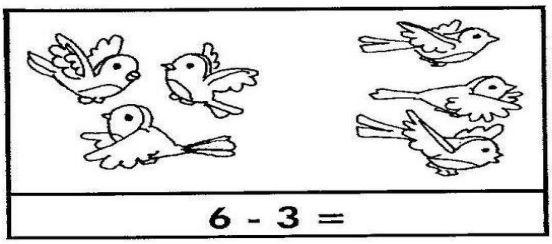

6 - 3 =

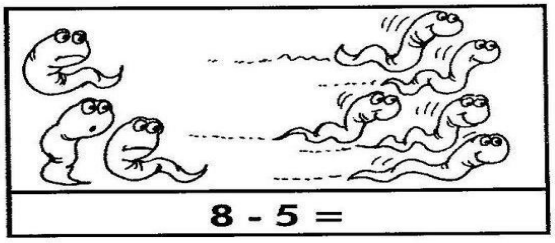

8 - 5 =

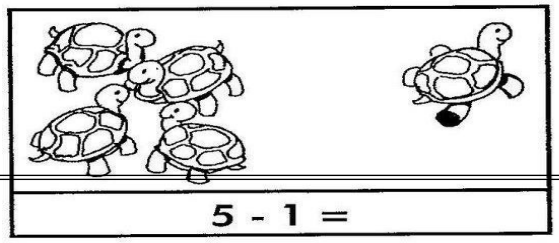

5 - 1 =

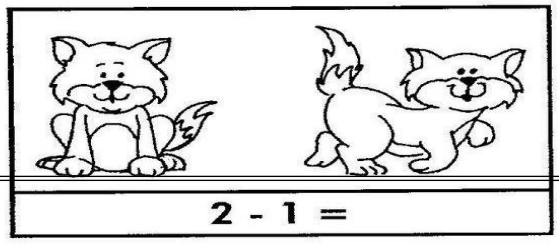

2 - 1 =

7)

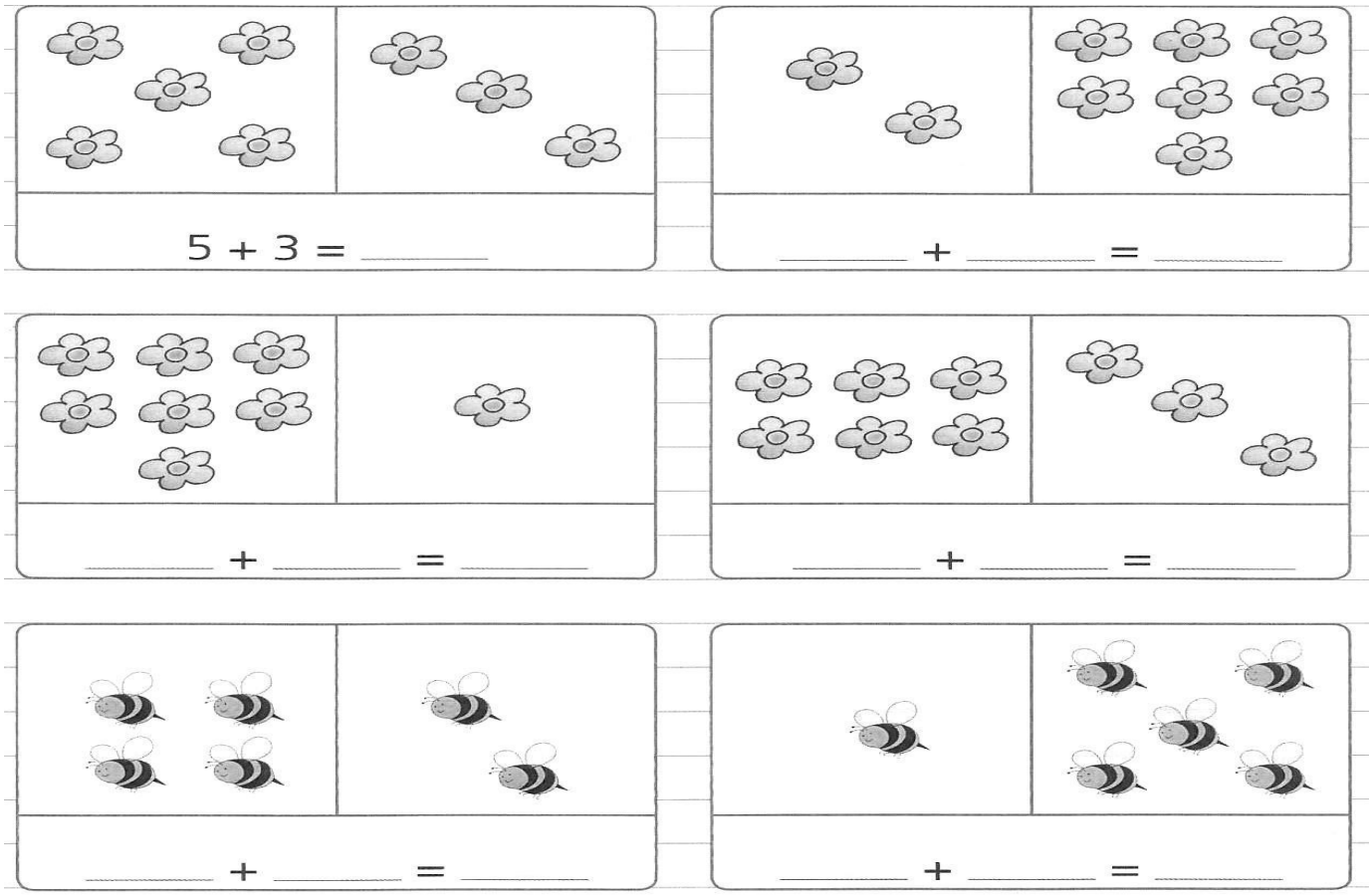

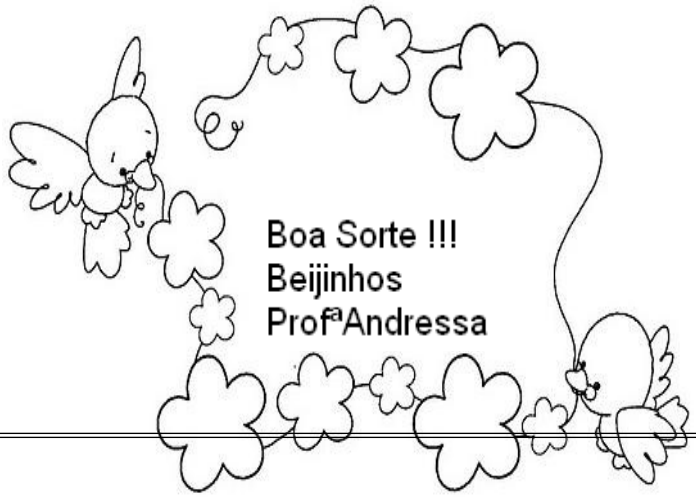

Resolva a adição.**(2,0-0,33)**