ESTADO DO CEARÁ
PREFEITURA DE ITAPIPOCA
SECRETARIA DE EDUCAÇÃO BÁSICA
COORDENADORIA PEDAGÓGICA

I SIMULADO DE MATEMÁTICA – 1º ANO – 2019.1

Baseado na Matriz de Referência do MAISPAIC

ESCOLA: _____	DATA: ___/___/___
NOME DO(A) ALUNO(A): _____	
TURMA: _____ TURNO: ( ) MANHÃ ( ) TARDE	

QUESTÃO 1 D1/N1

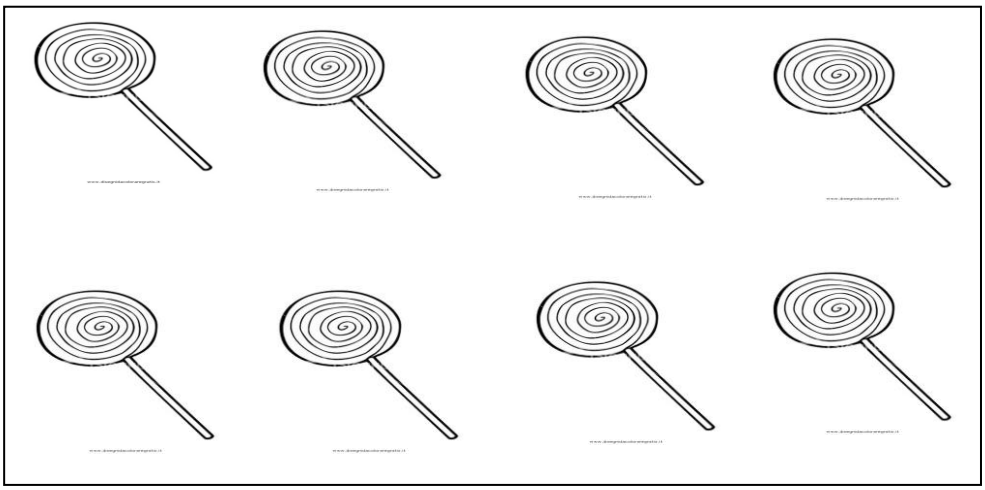

A 4

B 6

C 8

D 7

QUESTÃO 2 D2/N2

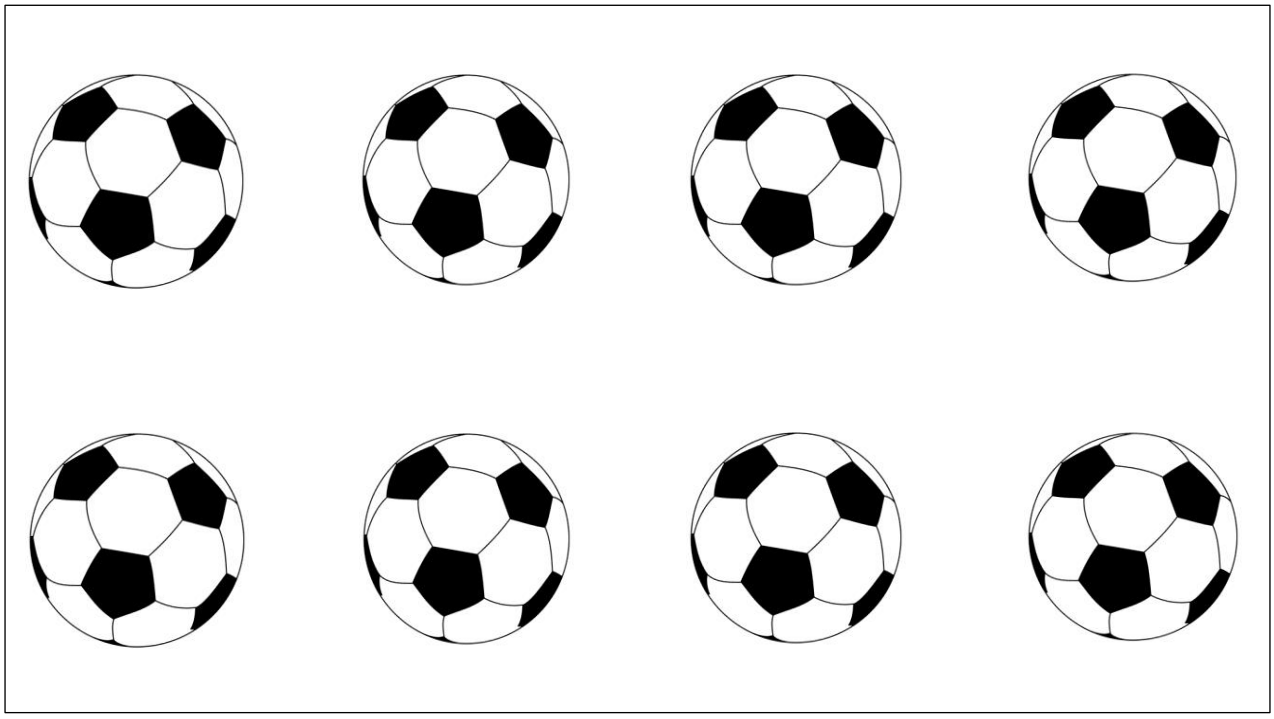

A 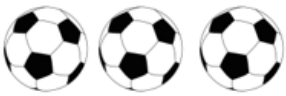

B 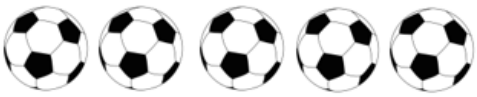

C 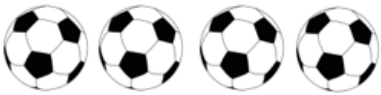

D 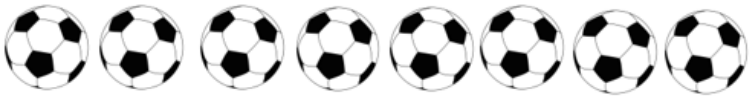

QUESTÃO 3 D4/N1

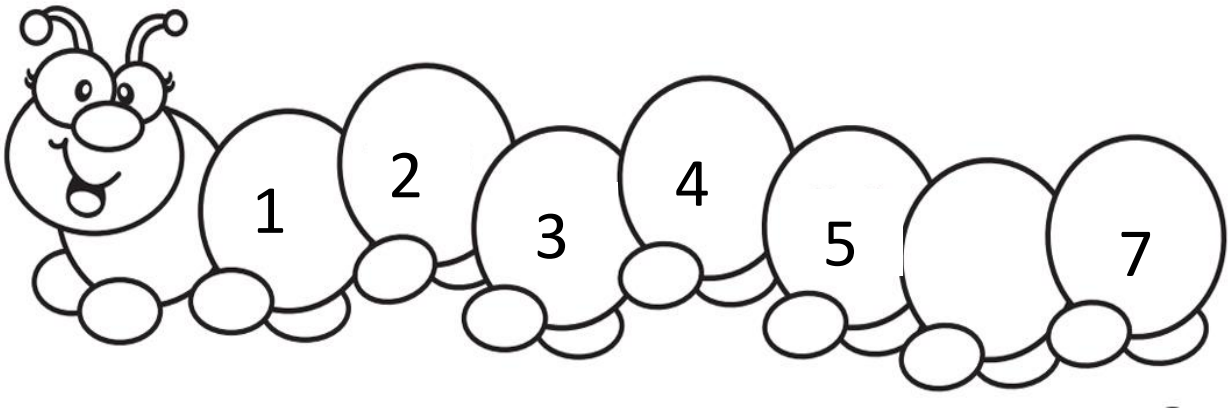

A 1

B 6

C 8

D 5

QUESTÃO 4 D17/N1

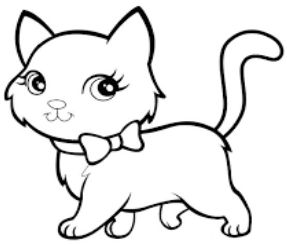

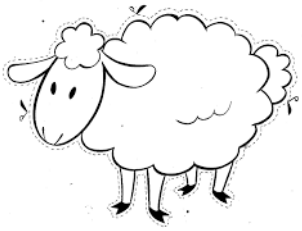

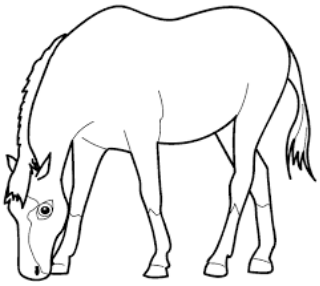

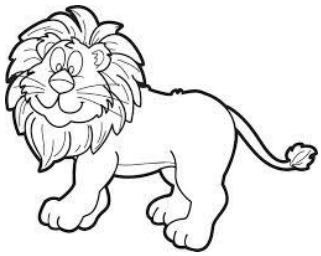

GATO	OVELHA	CAVALO	LEÃO

A GATO

B OVELHA

C LEÃO

D CAVALO

QUESTÃO 5 D18/N1

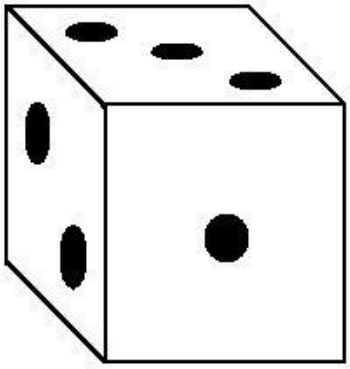

A 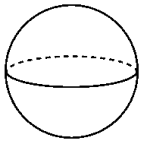

B 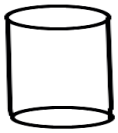

C 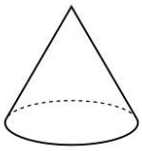

D 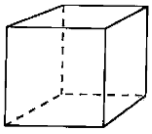

QUESTÃO 6 D24/N1

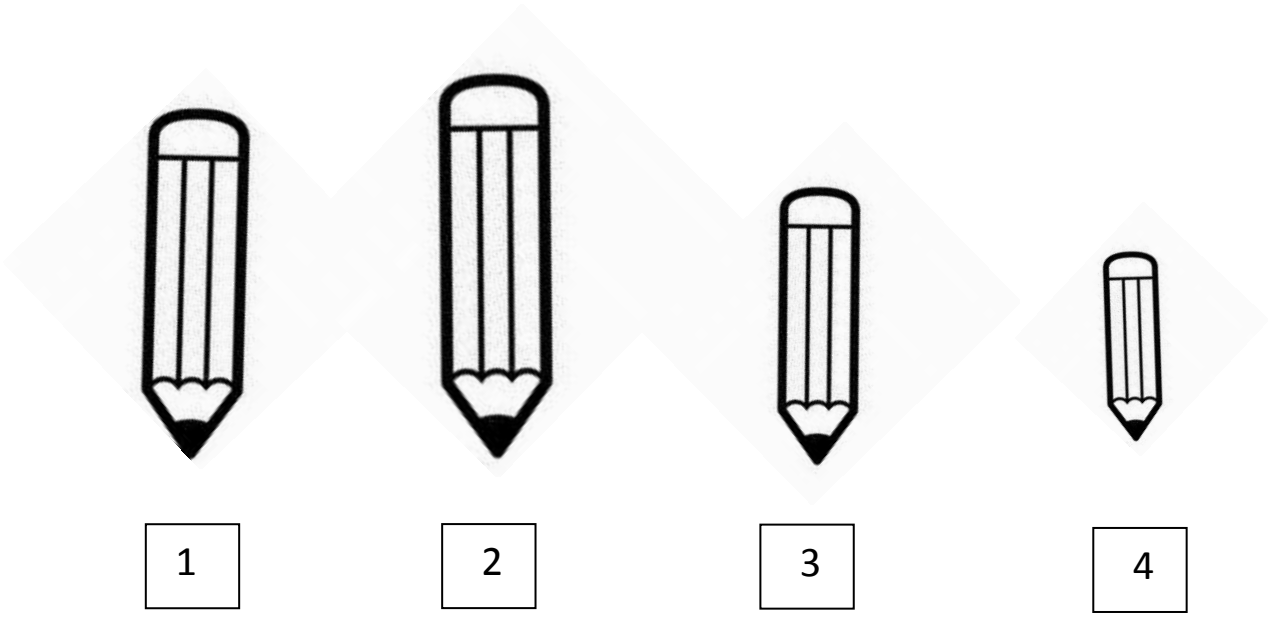

A 3

B 1

C 4

D 2

QUESTÃO 7 D17/N1

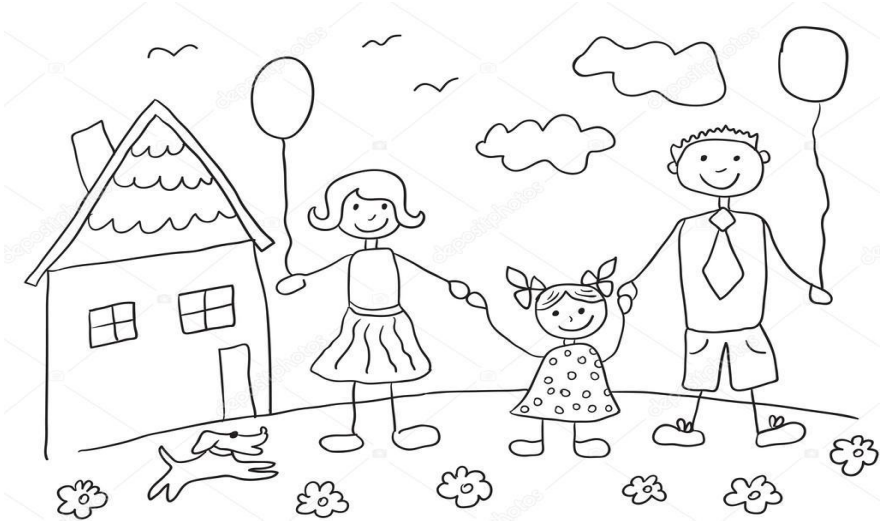

A CACHORRO

B MENINA

C HOMEM

D MULHER

QUESTÃO 8 D21/N1

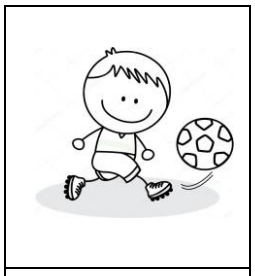

MANHÃ

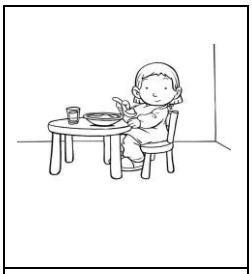

MEIO-DIA

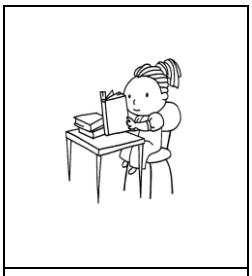

TARDE

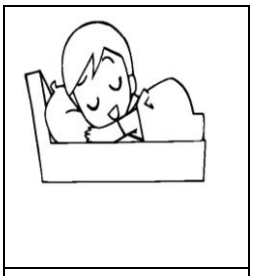

NOITE

A BRINCA

B DORME

C ALMOÇA

D ESTUDA

QUESTÃO 09 D21/N1

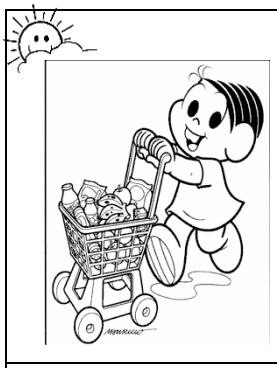	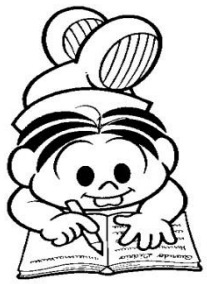	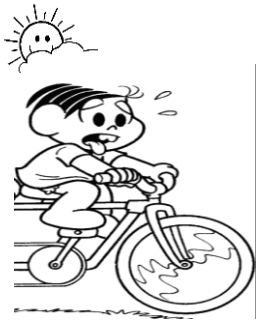	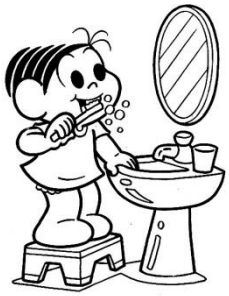	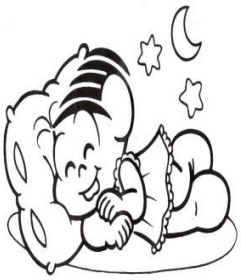
FAZ COMPRAS	ESTUDA	PEDALA	ESCOVA OS DENTES	DORME

A MANHÃ

B TARDE

C MEIO-DIA

D NOITE

QUESTÃO 10

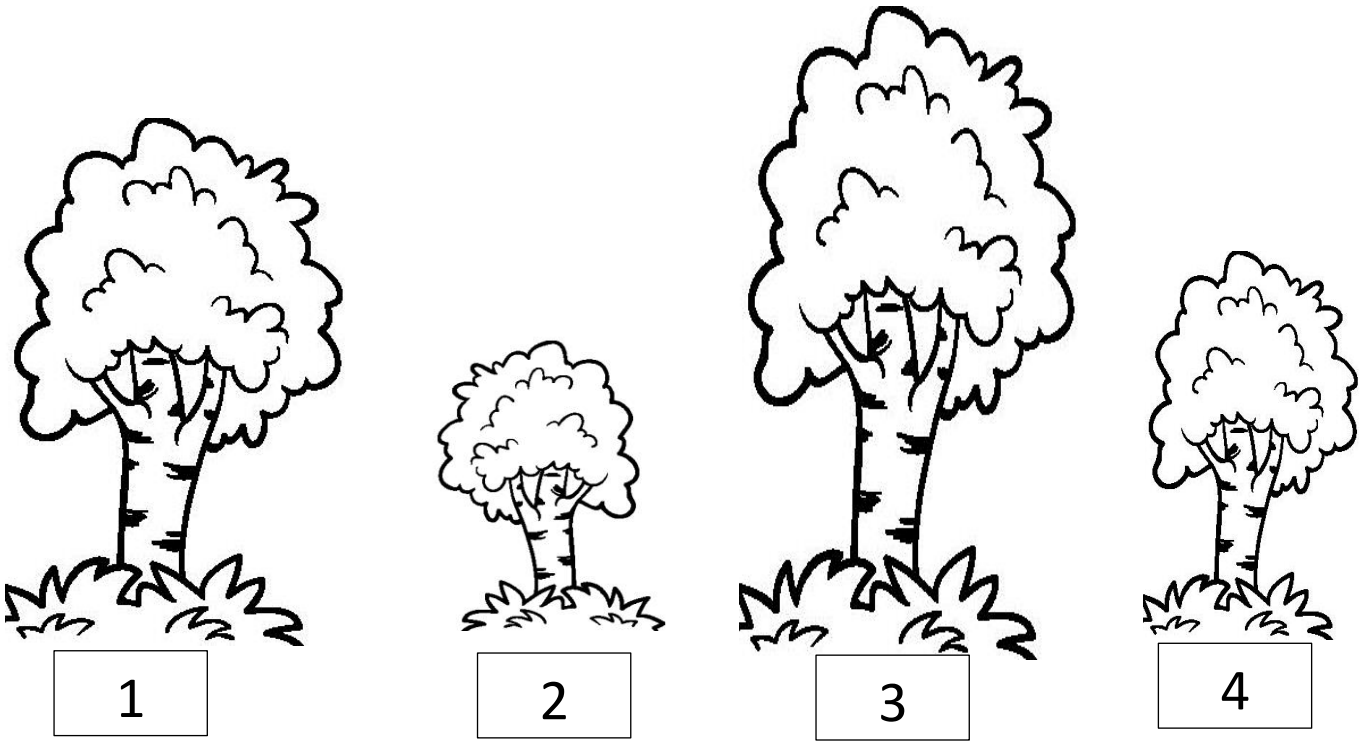

D24/N1

A 2

B 4

C 1

D 3

QUESTÃO 11

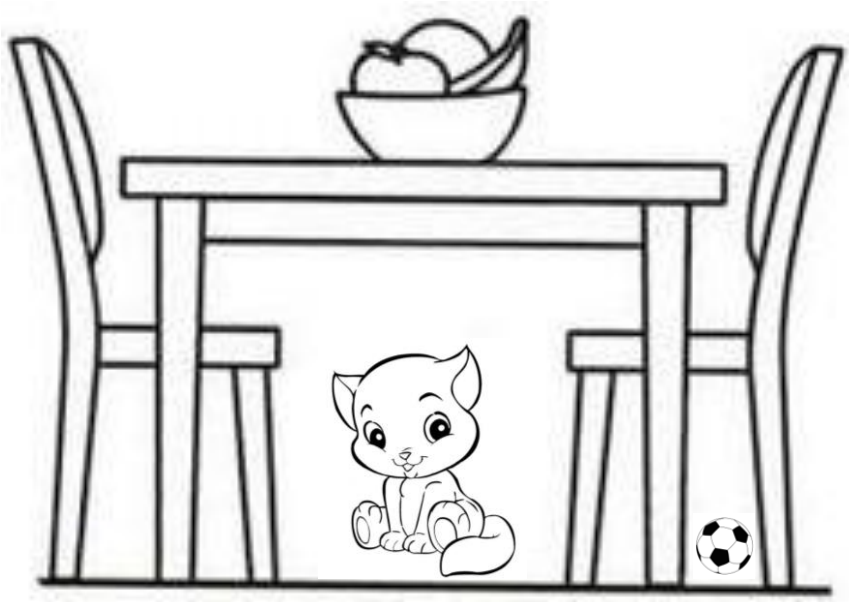

D17/N1

A GATO

B BOLA

C FRUTEIRA

D CADEIRA